GRADE 1

MISSING NUMBER MYSTERY

HELP DETECTIVE DANNY FIND THE MISSING NUMBERS!

1

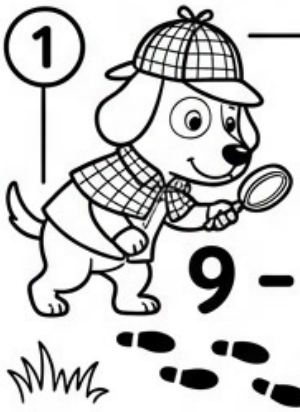

9 – ☐ = 3

2

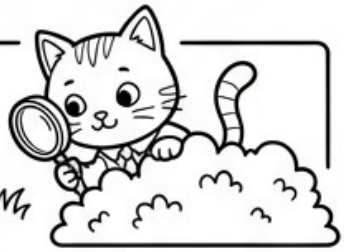

☐ – 2 = 6

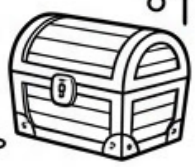

Mystery Clue:
What number is missing?

3

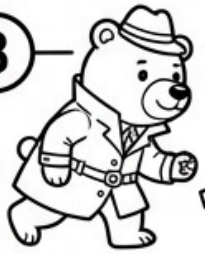

10 – ☐ = 7

4

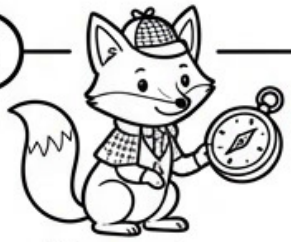

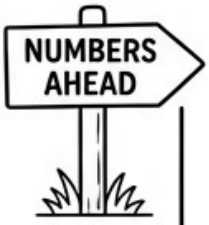

☐ – 5 = 1

5

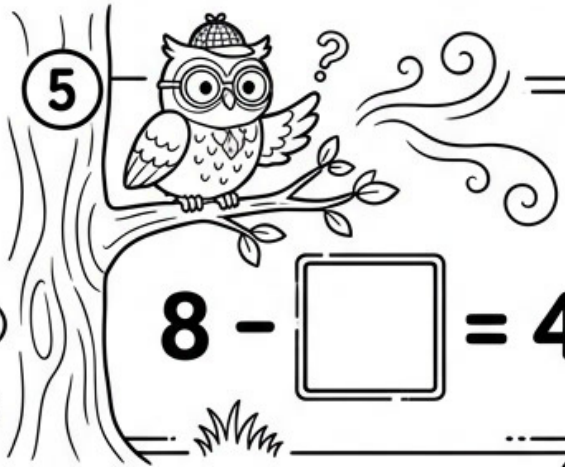

8 – ☐ = 4

6

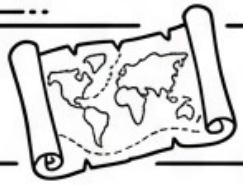

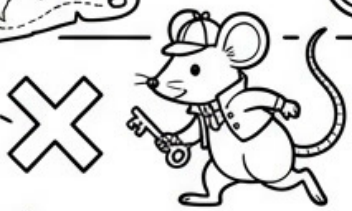

☐ – 3 = 5

NAME: _____ DATE: _____

www.simplemathdaily.com