Name: _____ Date: _____

Count and Add

Count the objects in each group and add them together!

1 + = ____

2 + = ____

3 + = ____

4 + = ____

5 + = ____

6 + = ____

7 + = ____

8 + = ____

9 + = ____

10 + = ____

11 + = ____

12 + = ____

www.simplemathdaily.com