Count and Find the Missing Number

Name: _____ Date: _____

1. 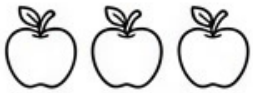

+ ☐ =

7 Apples

(Write 4 in box)

6. 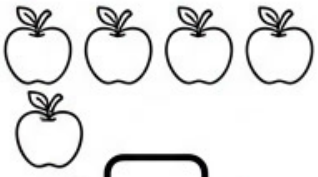

+ ☐ =

8 Apples

11. 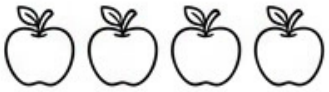

+ ☐ =

9 Apples

2. 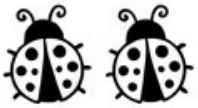

+ ☐ = 6

6 Ladybugs

7. 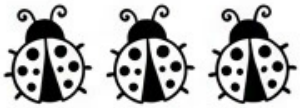

+ ☐ = 5

5 Ladybugs

12. 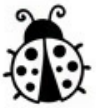

+ ☐ = 4

4 Ladybugs

3. 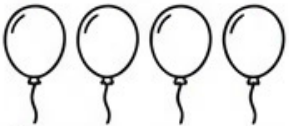

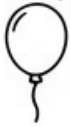

+ ☐ = 9

9 Balloons

8. 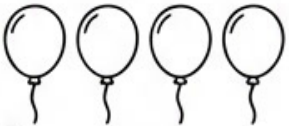

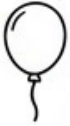

+ ☐ = 10

10 Balloons

13. 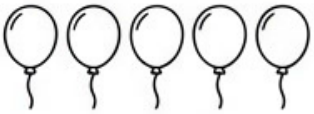

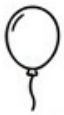

+ ☐ = 12

12 Balloons

4.

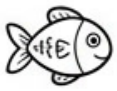

+ ☐ = 5

5 Fish

9. 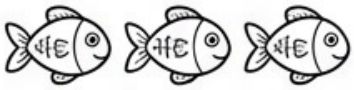

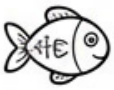

+ ☐ = 7

7 Fish

14. 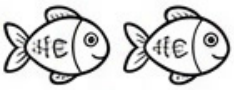

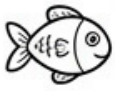

+ ☐ = 6

6 Fish

5. 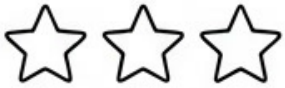

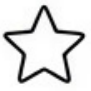

+ ☐ = 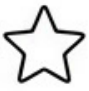

10 Stars

10. 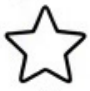

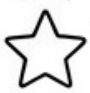

+ ☐ = 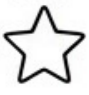

4 Stars

15. 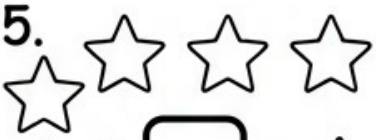

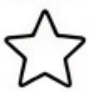

+ ☐ = 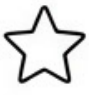

11 Stars

www.simplemathdaily.com